KERALA PUBLIC SCHOOLS

HOME ASSIGNMENT (20TH TO 31ST JULY)

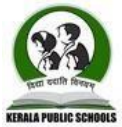

CLASS	SUBJECT	TOPIC / CHAPTER	MODULE / ASSIGNMENT	REFERENCE LINKS
II	**ENG LANG**	**The Sentence (Practice Worksheets)** **20.07.2020**	*** The work given below has to be done in the notebook.** **Worksheet – 1** **I) MATCH COLUMN (A) WITH COLUMN (B) TO MAKE SENTENCES**	

	A		B
1	Rina loves to play	a	comics.
2	Amrita is my	b	red.
3	My mother is	c	favourite season.
4	My favourite colour is	d	in a week.
5	My brother loves to read	e	younger sister.
6	Winter is my	f	very beautiful.
7	There are seven days	g	with her pet dog.

II) REWRITE THESE SENTENCES USING CAPITAL LETTERS AND FULL STOPS (.) OR QUESTION MARKS (?)

1. rohit plays guitar every evening
2. rina's mother teaches science in a school
3. i want to eat burgers
4. how many months are there in a year
5. we should eat healthy food
6. when do you go to sleep

III) TICK THE CORRECT OPTION BELOW

1. Hina and Sima _____

a. Pretty Dress.
b. are best friends.
c.black dog.

		22.07.2020	2. I have a _____ a. beautiful dress. b. good for health. c. reading a book. 3. Tina has a _____ a. read newspaper. b. go to the park. c. pet dog. 4. Rina lives in _____ a. Jamshedpur. b. books. c. summer vacation. 5. I want to _____ a. go party. b. buy a new dress for the party. c. pretty dress. 6. We should _____ a. water drink. b. is playing the guitar. c. help each other.	

		24.07.2020	**IV) WRITE FIVE SENTENCES TO DESCRIBE THE PICTURE.** 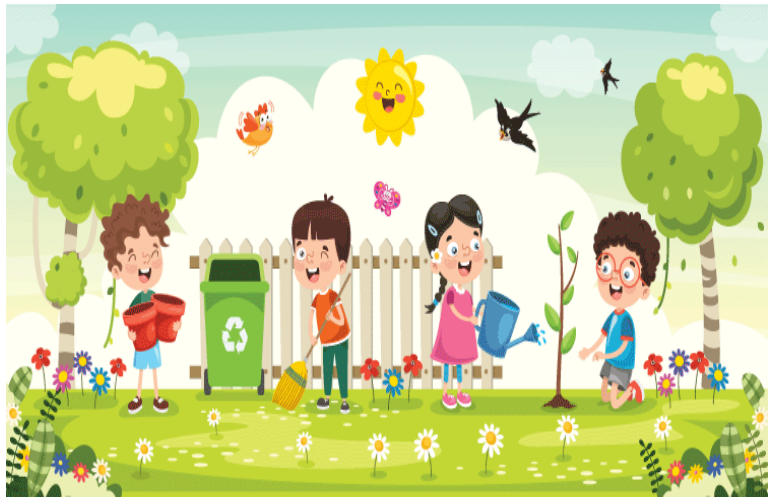 **1)** _____ **2)** _____ **3)** _____ **4)** _____ **5)** _____ **V) READ THE SENTENCES. TICK THE QUESTIONS.** 1. What is the name of your school ? ☐ 2. My best friend is coming over this weekend. ☐ 3. We grow tomatoes in our garden. ☐ 4.What do you want to become when you grow up ? ☐ 5.When do you go to sleep ? ☐ 6. My favourite colour is red. ☐ 7.I want to read a book. ☐ 8. Who is going with you to the party ? ☐	

(VI) PUT THESE WORDS IN CORRECT ORDER TO MAKE COMPLETE SENTENCES. USE CAPITAL LETTERS AND FULL STOPS.

1. won hockey the we match
A-)
2. is new dress this my
A-)
3. has colours rainbow the seven
A-)
4. fairy tales a am I reading book of
A-)
5. wear woolen we clothes winters in
A-)
6. sing beautifully rina
A-)
7. beautiful the are butterflies
A-)

ANSWER KEY-

I) 1g , 2e, 3f, 4b, 5a, 7d.

II) 1. Rohit plays guitar every evening.
2. Rina's mother teaches science in a school.
3. I want to eat burgers.
4. how many months are there in a year?
5. We should eat healthy food.
6. When do you go to sleep?

III) 1 b , 2a, 3c, 4a, 5b, 6c.

IV) 1)This is a picture of a garden
2) The sun is shining brightly.
3) The are meny beautiful flowers in the garden.
4) A boy is carrying two pots to plant flowers.
5) A girl is watering the plant.

		27.07.2020	V) 1,4,5,8 VI) 1) We won the hockey match. 2) This is my new dress. 3) The rainbow has seven colours. 4) I am reading a book of fairy tales. 5) We wear woollen clothes in winters. 6) Rina sings beautifully. 7) The butterflies are beautiful. **Worksheet - 2** **I) INSERT A QUESTION MARK (?) OR A FULL STOP (.) IN EACH OF THE SENTENCES.** 1. How do you go to school 2. I am wearing a red dress 3. Where are you going in the summer vacations 4. Who is your class teacher 5. Ranchi is the capital of Jharkhand 6. Who won the football match yesterday **II) READ THE PASSAGE ON " MY GARDEN " THERE ARE CAPITAL LETTERS AND FULL STOPS MISSING IN IT.WRITE IT CORRECTLY IN YOUR NOTEBOOK.** my garden contains different types of plants. For instance, it has different flowers such as roses, sunflowers, lilies and daisies these flowers are the easiest to grow and makes the garden look beautiful my garden also has different vegetables growing like tomato, carrots, sweet potato, cauliflower and bell pepper the garden has grass all over the area. sometimes I spend my entire day in the garden	

III) READ THE SENTENCES and TICK THE CORRECT SENTENCES.

1. Swimming is good for health. ☐
2. i study in standard II ? ☐
3. aman is afraid of spiders ☐
4. My mother cooks delicious food. ☐
5. Rina and Mina are best friends . ☐

29.07.2020

IV) REWRITE THESE SENTENCES USING CAPITAL LETTERS, FULL STOPS OR QUESTION MARKS.

1. maya lives in London
2. I have a beautiful hat
3. do you have a blue pen
4. what is a leap year
5. I am reading an interesting book
6. where do you live
7. my mother gave me a bag

V) MATCH COLUMN (A) WITH COLUMN (B) TO MAKE SENTENCES

	A		B
1	I am going to play	a.	good habbit
2	They are going	b.	drinking milk
3	Reading is a	c.	eat ice cream
4	Rohan is	d.	with my friends
5	She loves to	e.	pet dog
6	We have a	f.	to London

31.07.2020

VI)

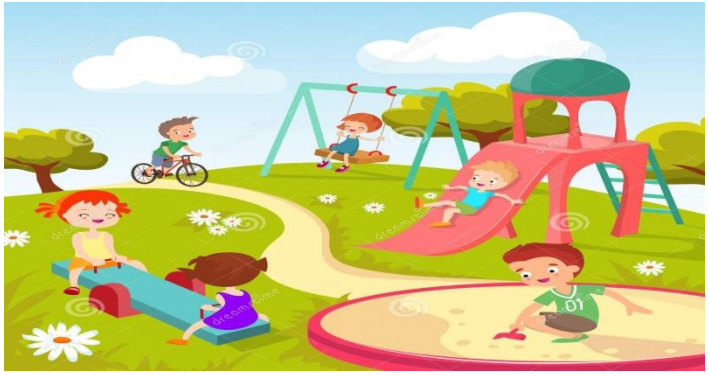

WRITE FIVE SENTENCES TO DESCRIBE THE PICTURE.

1) _____
2)_____
3)_____
4)_____
5)_____

ANSWER KEY:

I) 1. How do you go to school?
2. I am wearing a red dress.
3. Where are you going in the summer vacations?
4. Who is your class teacher?
5. Ranchi is the capital of Jharkhand.
6. Who won the football match yesterday?

II) My garden contains different types of plants. It has different flowers such as roses, sunflowers, lilies and daisies. These flowers are the easiest to grow and makes the garden look beautiful .My garden also has different vegetables growing like tomato, carrots, sweet potato, cauliflower and bell pepper.The garden has grass all over the area. Sometimes I spend my entire day in the garden.

III) 1,2, 5.

			IV) 1. Maya lives in London. 2. I have a beautiful hat. 3. Do you have a blue pen? 4. What is a leap year? 5. I am reading an interesting book. 6. Where do you live? 7. My mother gave me a bag. V) 1d, 2f, 3a, 4b, 5c. VI) 1) This is a picture of a park. 2) A boy is sliding on the slide. 3) A boy is riding a bicycle. 4) A girl is enjoying swinging on a swing. 5) The park is very beautiful.	
	ENG LIT	**Who has seen the Wind? (Poem) (Practice Worksheets)** **21.7.2020**	*** The work given below has to be done in the notebook.** **<u>Worksheet – 1</u>** **I. Quote from memory** Who has _____? _____ ; But _____ _____ through. **II. Give one word** 1. shaking a little -- 2. going through a place – 3. going past something— **III. Opposites** 1) seen x 2) trembling x	

		23.7.2020	**IV. Answer the following question** 1) Who has seen the wind? Ans._____. 2) What happens when the wind passes through? Ans. _____. **V. Reference to context** 1) Who has seen the wind? Neither I nor you. a) Whom does I refer to in the above lines? Ans._____. b) Who has seen the wind? Ans._____. **VI. Make sentences** 1. wind – **2.** trembling – **<u>Answers:</u>** **I. Quote from memory** Who has seen the wind? Neither I nor you; But when the leaves hang trembling The wind is passing through.	

II. Give one word

1. shaking a little --trembling
2. going through a place –passing through
3. going past something—passing by

III. Opposites

3) seen x unseen

4) trembling x still

IV. Answer the following question

3) Who has seen the wind?
Ans. No one has seen the wind.

4) What happens when the wind passes through?
Ans. The trees bow down their heads when the wind passes through.

V. Reference to context

1) Who has seen the wind?
Neither I nor you.

a) Whom does I refer to in the above lines?
Ans. I refers to the poet in the above lines .

b) Who has seen the wind?
Ans. No one has seen the wind.

VI. Make sentences

1.wind – The wind blew strongly.
2.trembling – Riya was trembling with fear.

		28.7.2020 30.7.2020	**<u>Practice Worsheet – 2</u>** **I. Quote from memory** Who _____? _____; But _____heads _____by. **II. Give one word** 1. not the one or the other of two things or people ---- 2. move head forwards and backwards------ **III. Opposites** 5) neither x 6) down x **IV. Answer the following question** 5) What happens when the wind passes by the trees? Ans._____ 6) What does the head of a tree mean? Ans._____ **V. Reference to context** 2) But when the trees bow down their heads, The wind is passing by. a) What happens when the wind passes by the trees? Ans._____ .	

b) Name the poet.
Ans. _____

IV. Make sentences

3. leaves----
4. hang -----

Answers:

I. Quote from memory

Who has seen the wind?
Neither you nor I;
But when the trees bow down their heads
The wind is passing by.

II. Give one word

1. not the one or the other of two things or people --neither
2. move head forwards and backwards---bow down

III. Opposites

7) neither x nor

8) down x up

IV. Answer the following question

7) What happens when the wind passes by the tree?
Ans .The trees bow down their heads when the wind passes by the trees.

8) What does the head of a tree means?
Ans. The head of a tree means the top most part of the tree.

			V. Reference to context 2). But when the trees bow down their heads, The wind is passing by. a) What happens when the wind passes by the trees? Ans. The trees bow down their heads when the wind passes by the trees. b) Name the poet. Ans. The name of the poet is Christina Rossetti. **VI. Make sentences** 1.leaves----The trees shed their leaves in autumn. 2.hang -----He tried to hang the bell around the cat's neck.	
	HINDI LANG	**संज्ञा** **20.07.2020** **22.07.2020** **24.07.2020**	**संज्ञा (अभ्यास कार्य)** **1° इनके नाम लिखें –** क) दो वस्तुओं के नाम – ख) दो व्यक्तियों के नाम – ग) दो दिनों के नाम – घ) दो नदियों के नाम - **अभ्यास कार्ये** **2° संज्ञा शब्द पर गोला लगाएँ –** क) मैं घर कोई ख) बगीचा ऊपर गीला ग) काम नाक सूखा घ) खरगोश उसका बैठा **3. रिक्त स्थान की पूर्ति करें –** क) प्राणी - ---------- ---------- ख) पक्षी - ---------- ---------- ग) सहायक - ---------- ----------	

		27.07.2020 **29.07.2020** **31.07.2020**	घ) त्योहार - ---------- ---------- **वाक्य (अभ्यास कार्य)** **4. शब्दों को क्रमनुसार लिखकर वाक्य पूरा करें –** क) की है गेंद लाल रंग। ख) निकाल सूरज है रहा। ग) मैदान हैं खेल बच्चे में रहे। घ) जाना मुझे है विद्यालय। **5. सार्थक वाक्य पर [सही] लिखें –** क) है चाँद गोल। [ ] चाँद गोल है। [ ] ख) बैठा है बंदर पेड़ पर। [ ] बंदर पेड़ पर बैठा है [ ] ग) खरगोश भाग रहा है। [ ] है भाग खरगोश रहा [ ] घ) बच्चा सो रहा है। [ ] है सो बच्चा रहा। [ ] **6. दिए गए शब्दों से वाक्य बनाएँ –** क) होली ख) चिड़िया ग) विद्यालय घ) आम **<u>उत्तर कुंजी</u>** **संज्ञा (अभ्यास कार्य)** **1° इनके नाम लिखें –** क) दो वस्तुओं के नाम – बोतल, पेंसिल ख) दो व्यक्तियों के नाम – रोहन, सुनीता ग) दो दिनों के नाम – रविवार, मंगलवार घ) दो नदियों के नाम – गंगा, यमुना **अभ्यास कार्ये** **2° संज्ञा शब्द पर गोला लगाएँ –** क) मैं [घर] कोई ख) [बगीचा] ऊपर गीला	

			ग) काम [नाक] सूखा घ) [खरगोश] उसका बैठा **3. रिक्त स्थान की पूर्ति करें** – क) प्राणी - बालक, गौरैया ख) पक्षी - कबूतर, कोयल ग) सहायक – किसान, दरजी घ) त्योहार - क्रिसमस, दीपावली **वाक्य (अभ्यास कार्य)** **4. शब्दों को क्रमनुसार लिखकर वाक्य पूरा करें** – क) गेंद लाल रंग की है। ख) सूरज निकाल रहा है। ग) बच्चे मैदान में खेल रहे हैं। घ) मुझे विद्यालय जाना है। **5. सार्थक वाक्य पर [सही] लिखें** – क) है चाँद गोल। [ ] चाँद गोल है। [सही] ख) बैठा है बंदर पेड़ पर।[ ] बंदर पेड़ पर बैठा है [सही] ग) खरगोश भाग रहा है।[सही] है भाग खरगोश रहा [ ] घ) बच्चा सो रहा है। [सही] है सो बच्चा रहा। [ ] **6. दिए गए शब्दों से वाक्य बनाएँ** – क) होली – होली रंगों का त्योहार है। ख) चिड़िया – चिड़िया उड़ गई। ग) विद्यालय – मेरा विद्यालय बहुत बड़ा है। घ) आम – आम फलों का राजा है। **नोट:-उपरोक्त कार्य अपनी अभ्यास पुस्तिका [नोट बुक] में लिखें।**	

	HINDI LIT	**हिन्दी साहित्य** **हमारा पर्व** **दीपावली** **(21.7.2020)**

		(30.7.2020)	**5.रिक्त स्थान भरें-** क. तुम तो बहुत निपुण हो| ख.दीपक बाजार से शेर का मुखौटा लाया | ग.लोगों ने दीप जलाए| घ.छोटे बच्चे फुलझड़ी से मन बहला रहे थे| **6.सही वर्तनी पर गोला करें-** क. पटाका पटाखा पठाखा ख.लक्ष्मी लक्ष्मी लक्षमी ग.आतिशबाजी अतिशबाजी आतिसबाजी घ.मीठाई मिठाई मिठइ **7.वाक्य बनाएँ-** 1.दीपावली – 2.मुखौटा 3.प्रतीक्षा 4.दीए (वाक्य स्वयं बनाने का अभ्यास करें)	
	MATHS	**20. 7. 20** **21. 7. 20**	**I Subtract the numbers :** a) 65 – 48 = b) 87 – 54 = c) 76 – 06 = d) 59 – 18 = **II Subtract by counting backwards on the number line :** a) 46 – 8 = b) 94 – 6 =	https://youtu.be/NgXm1kaxnlI

		22. 7. 20	**III Write the subtraction facts :** a) 5 + 4 = 9 b) 3 + 8 = 11 c) 6 + 2 = 8 d) 9 + 1 = 10	
		23. 7. 20	**IV Write the addition facts :** a) 14 – 7 = 7 b) 18 – 4 = 14 c) 6 – 4 = 2 d) 9 – 2 = 7	
		24. 7. 20	**V Circle the correct answer :** a) 19 + 0 = ☐ = 0 + 19 (0 / 19) b) 12 – 0 = ☐ = 0 + 12 (12 / 0) c) 9 + 3 = 12 = ☐ + 9 (9 / 3) d) 14 – 9 = ☐ + 2 = 7 (7 / 5)	
		25 . 7. 20	**VI Mental Maths:** a) Which number is one less than 90? b) 59 – 9 = c) What is the next number? 23 , 21, 19 , 17 , 15, ___. d) 6 + __ = 11 **e)** 13 – 7 =	

27. 7. 20

I Find the difference:

a) 82 – 42

```
  82
- 42
```

b) 74 – 36

```
  74
- 36
```

c)

```
     H  T  O
     8  3  6
-    5  2  9
```

d)

```
     H  T  O
     3  4  2
-       7  5
```

28. 7. 20

II Find the difference and check:

a) 83 – 54 =

b) 94 – 32 =

c) 537 – 368 =

d) 383 – 25 =

29. 7. 20

III Find the missing digits:

a)

```
  T   O
  ?   8
- 2   ?
```

b)

```
  T   O
  6   9
- 2   ?
```

			c) H T O ? 6 9 - 5 2 ? [ ] d) H T O 7 5 ? - ? ? 2 [ ]	
		30. 7. 20	**IV Word Problems :** 1) Peter had 41 marbles. Mike gave Peter some more marbles and then he had 65 in all. How many marbles did mike give to Peter. 2) A school has 738 students. 215 left the school. How many are there in the school now. 3) There are 640 stickers in a box. Gracy takes 325 stickers. How many are left. **V Words Problem:** 1) There are 67 birds families living near the mountains. If 32 birds families flew away for winter, how many birds families were left near the mountains. 2) Out of 879 children of the town 698 go to school. How many children do not go to school ? 3) Sally had 779 dimes in her bank. She spend 338 of her dimes. How many dimes does she have now ?	
		31. 7. 20	**VI Mental Sums:** 1) Write the odd number between a) 75 and 85 __ __ __ __ 2) Pick out the odd numbers a) 76 , 83 , 29 , 46 , 33 3) Count by two's a) 183 __ __ __ __ __ __	

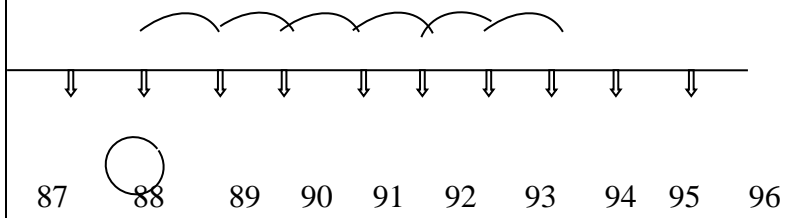

		1. 8. 20	4) Put the sign > < a) 194 ____ 184 5) Smallest 2 digit number. 6) Biggest 2 digit number. 7) Smallest 3 digit number.	
		MATHS ANSWERS	**Answers** **I Subtract the numbers:** a) 65 – 48 = 17 b) 87 – 54 = 33 c) 76 – 06 = 70 d) 59 – 18 = 41 **II Subtracting by counting backwards on the number line:** 37 38 39 40 41 42 43 44 45 46 = 38	

= 88

III Write the subtraction facts:

a) 9 – 4 = 5 9 – 5 = 4
b) 11 – 8 = 3 11 – 3 = 8
c) 8 – 2 = 6 8 – 6 = 2
d) 10 – 1 = 9 10 – 9 = 1

IV Write the addition facts:

a) 7 + 7 = 14 7 + 7 = 14
b) 14 + 4 = 18 4 + 14 = 18
c) 2 + 4 = 6 4 + 2 = 6
d) 7 + 2 = 9 2 + 7 = 9

V Circle the correct answer:

a) 19 + 0 = ☐ = 0 + 19 (0 / 19)

b) 12 – 0 = ☐ = 0 + 12 (12 / 0)

c) 9 + 3 = 12 = ☐ + 9 (9 / 3)

d) 14 – 9 = ☐ + 2 = 7 (7 / 5)

VI Mental Maths:

a) Which number is one less than 90? = 89

b) 59 – 9 =50

c) What is the next number?

23 21, 19 , 17 , 15, 13 .

d) 6 + 5 = 11

e) 13 – 7 = 6

I. Find the difference:

b) 82 – 42

```
 82
- 42
-------
 40
------
```

b) 74 – 36

```
 74
- 36
----------
 38
----------
```

c)

```
     H  T  O
     8  3  6
-    5  2  9
---------------
     3  0  7
---------------
```

d)

```
     H  T  O
     3  4  2
-       7  5
---------------
     2  6  7
--------------
```

II. Find the difference and check:

e) 83 – 54 = 29 ⇨ 29 + 54 = 83
f) 94 -- 32 = 62 ⇨ 62 + 32 = 94
g) 537 -- 368 = 169 ⇨ 169 + 368 = 537
h) 383 – 25 = 358 ⇨ 358 + 25 = 383

III. Find the missing digits:

b)
```
  T   O
  6   8
- 2   3
-------
  4   5
-------
```

b)
```
  T   O
  6   9
- 2   2
-------
  4   7
-------
```

c)
```
  H   T   O
  9   6   9
- 5   2   1
-----------
  4   4   8
-----------
```

d)
```
  H   T   O
  7   5   6
- 1   5   2
-----------
  6   0   4
-----------
```

IV. Word Problem:

1. No. of marbles Mike gone = 6 5

   No. of marbles Peter had = - 4 1

   Total no. of marbles Mike gave. = 2 4

2. No. of students in school = 7 3 8

No. of students left = - 2 1 5

Total no. of students in school = 5 2 3

3. No. of stickers in a box = 6 4 0

No. of stickers Gracy took = - 3 2 5

Total no. of stickers left = 3 1 5

V. Word Problem:

1. No. of birds families = 6 7

No. of birds families = - 3 2

Total no. of birds families left. = 3 5

2. No. of children in town = 8 7 9

No. of children go to school = - 6 9 0

No. of children do not go to school.= 1 8 1

3. Amount of dimes Shally has = 7 7 9

Amount of dimes she spend = - 3 3 8

Total amount of dimes she has no 4 4 1

VI. Mental Maths:

1. Write the odd number between

a) 75 and 85 __ __ __ __

a) 77 , 79 , 81 , 83

			2. Pick out the odd numbers a) 76 , 83 , 29 , 46 , 33 a) 83 , 29 , 33 3. Count by two's a) 183 __ __ __ __ __ __ a) 185 , 187 , 189 , 191 , 193 4. Put the sign > < a) 194 > 184 5. Smallest 2 digit number.= 10 6. Biggest 2 digit number.= 99 7. Smallest 3 digit number= 10	
	SCIENCE	Ch – **8 : Safety and First Aid 20.07.20**	**REVISION ASSIGNMENTS** **CH- 8 SAFETY AND FIRST AID** **I. Fill in the blanks**. 1. Accidents takes place when we are _____. 2. Cross the road only at _____. 3. Do not play with _____ objects. 4. Never push others from a _____. 5. Always _____ to your teacher.	https://youtu.be/_lDz5fw5cOU

		21.07.20 **22.07.20** **23.07.20** 24.07.20	**II. <u>Write True or False</u>.** 1.We should always walk on the pavement. 2. We should not follow the rules of the games. 3. We should not stand in front of the swing. 4. We should taste medicines on our own. **III.<u>Think and write reasons for the following</u>.** 1.We should not disturb the driver of a moving vehicle. 2.We should not play on the road. 3.We should not jump on the desks. **IV<u>. Draw road signs for</u>**: 1. Hospital ahead 2. No entry 3. No left turn 4. No horn **V. Mention three safety rule you should follow at school**. i) ii) iii) **<u>ANSWERS</u>** **I. <u>Fill in the blanks</u>:** 1.careless 2.pavement 3.sharp 4.swing/slide/see-saw 5.listen **II. <u>True or False</u>:** 1.true 2.false 3.true 4.false	https://youtu.be/CqH2QYt6oOc

			III. <u>Think and write reasons for the following</u>. 1.we should not disturb the driver of a moving vehicle as this may lead to an accident. 2.we should not [play on the road as we hurt ourselves. 3.we should not jump on the desks as we may fall and get hurt. **IV. Draw road signs for**: 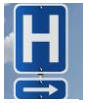 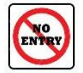 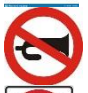 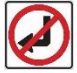 **V. Mention three safety rule you should follow at school**. i)walk in a line. ii)do not push each other. iii)do not **<u>27.07.20 to 31.07.20</u>**	
		27.07.20 **28.07.20**	**VI) <u>Fill in the blanks</u>**: 1. Stand in a _____ while waiting for a bus. 2. Never taste _____ on your own. 3. Always wear a _____ while travelling in a car. 4. Never _____ the driver of a moving vehicle. 5. Do not touch the _____ with wet hands **VII) Mention three safety rule you should follow at home**. i) ii) iii)	

		29.07.20	**VIII) <u>Answer the following</u>** : 1. What can accidents do for us? 2. How can we be safe on road? 3. What is first aid?	
		30.07.20	**IX) Mention three safety rule you should follow while playing**. i) ii) iii)	
		31.07.20	**IX) Mention three safety rule you should follow while playing**. i) ii) iii)	
			<u>ANSWERS(27.07.20 to 31.07.20)</u> VI) **<u>Fill in the blanks</u>** 1.queue 2.medicine 3.seatbelt 4.disturb 5.electric switches **VII) Mention three safety rule you should follow at home**. 1. Never taste medicines on your own. 2. Do not touch electric wires and plugs 3. Do not try to light a matchstick. **VIII) <u>Answer the following</u>** : 1. Accidents can cause injury and harm our body. 2. We can be safe on road: a)by walking on the pavement. b)by always wearing a seatbelt while travelling 3. First aid is the medical help we given before the doctor comes.	

			IX) Mention three safety rule you should follow while playing. i)do not play on the road. ii)follow the rules of the games. iii)do not play near open manholes **X) Mention three safety rule you should follow on the road** i)walk on the pavement. ii)never run across the road. iii)cross the road only at zebra crossings	

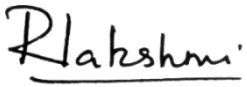

DIRECTOR ACADEMICS